



POMLKA CELÁ

i Pomlka celá má **4 doby** a visí na 4. lince.




Ú Obtáhni 4. linku žlutě a pak dopiš celé pomlky.




POMLKA PŮLOVÁ


i Pomlka půlová má **2 doby** a leží na 3. lince.



Ú Obtáhni 3. linku modře a pak dopiš půlové pomlky.

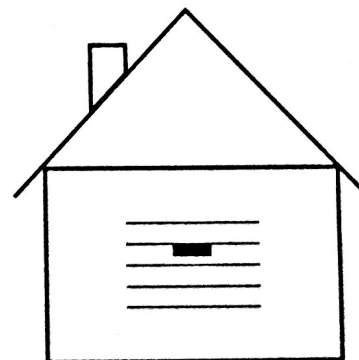


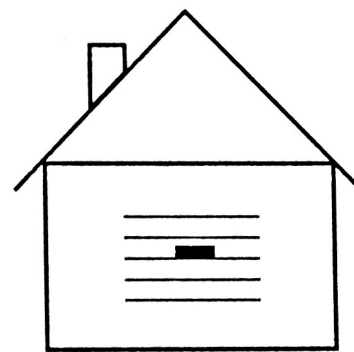




Ú Dopiš pomlky podle počtu dob.





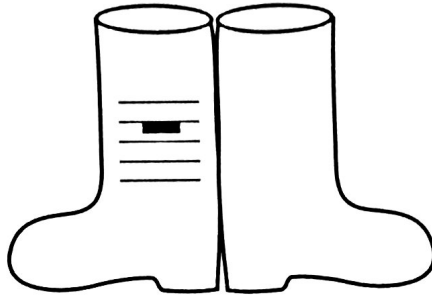
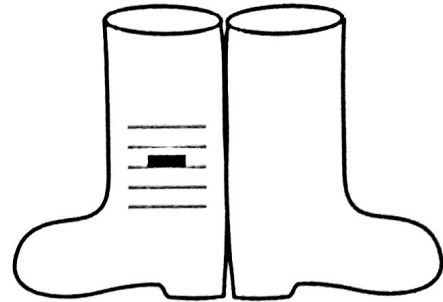
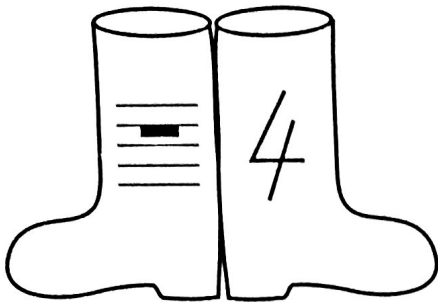
Ú Jaká pomlka bydlí v domečku?

- do střechy dopiš číslicí počet dob pomlky
- domečky s celou pomlkou vybarvi zeleně, s půlovou pomlkou oranžově



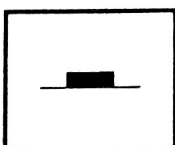

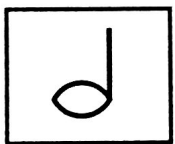
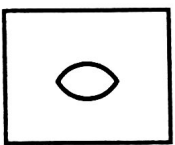





Napiš do druhé boty číslicí na kolik dob počítáme pomlku.



Najdi pomlčkám a notám cestu k číslici, která určuje její délku. Vezmi si na pomoc barevné pastelky.





Ú

Vybarvi obrázek:

- plochy s notou celou vybarvi žlutě
- plochy s notou půlovou vybarvi červeně
- plochy s pomlčkou celou vybarvi modře
- plochy s pomlčkou půlovou vybarvi zeleně